Year 2 Home Learning Week 1

	Phonics	GPS	English	Maths
Monday	Phase 4 - I Spy and Read worksheet	Sentence Substitution	Question – How has farming changed over time? What Do You Know About Farming? What do you already know about farming and what would you like to find out? Write at least three questions down (don't forget to use a question mark). Research into farming (with an adult) to answer your questions. Write your answers.	Number Recognition and Formation Practise number formation on the worksheet. After, somebody at home could call out a number for you write this down. Check formation is correct. Fill in the missing numbers and don't forget how to form the numerals correctly.
Tuesday	Phase 5 – Alternative Spelling for 'ai' and 'ee' Matching Sheets	Create a New Sentence Game https://www.phonicsplay.co.uk/resources/phase/3/sentence-substitution-ph3	Research Farming Research into farming and how it has changed over time. Circle images of farming in the past on the worksheet. Write facts you have found interesting. Remember sentence structure. Use a capital letter, finger spaces and a full stop. Also think about your handwriting and the size of your letters. .	100 Square. Practise counting in 1s to 100. Use the 100 square to help you. Colour all of the multiples of 10 in blue and practise counting in 10s from 0 – 100. Somebody to call out a multiple of 10. You are to continue counting in multiples of 10 to 100.
Wednesday	Alien Words	Grammar and Punctuation Challenge Cards	Food from the Farm Discuss food that comes from the farm. What is your favourite food? Where does it come from? Draw your favourite meal and label this. With somebody at home discuss where the food comes from. Does it come from a plant or an animal?	100 Square Count in 1s to 100. Count in 10s to 100. On the 100 square from yesterday colour the multiples of 2 in red. What do you notice? Discuss. Practise counting in 2s to 100.
Thursday	Phase 5 Picture and Caption Matching	Year 2 Common Exception Words and Word Search	Shopping List Write a shopping list for you and your family. With somebody at home discuss where each item comes from. Does it come from a plant, an animal or both? Sorting Food sheets to cut and stick.	Place Value Continue to practise counting in 2s and 10s to 100. Complete the Tens and Ones sheets.
Friday	Online Phonic Games Play with an adult at home. Time trials – flashcards. Can you beat your previous time? https://www.phonicsbloom.com/uk/game/flash-cards-time-trial?phase=3# Match the correct image to the word game. https://www.phonicsplay.co.uk/resources/phase/3/pick-a-picture	Punctuation Worksheet	Guided Reading – The Big Breakfast https://www.oxfordowl.co.uk/for-school/oxford-owl-ebook-collection?utf8=%E2%9C%93&query=&age_group=age+6-7&series=&level=&book_type=&view_style=image# Answer questions. Link two short words to create a longer word.	Place Value Name the numerals to get started. Circle any numbers you are unsure of. Ask somebody at home to help you practise number recognition to 100. Then answer the Tens and Ones questions.

Phonics - Monday

I Spy and Read – Draw a line to the matching picture when you have read each word.

tent

gift

nest

shelf

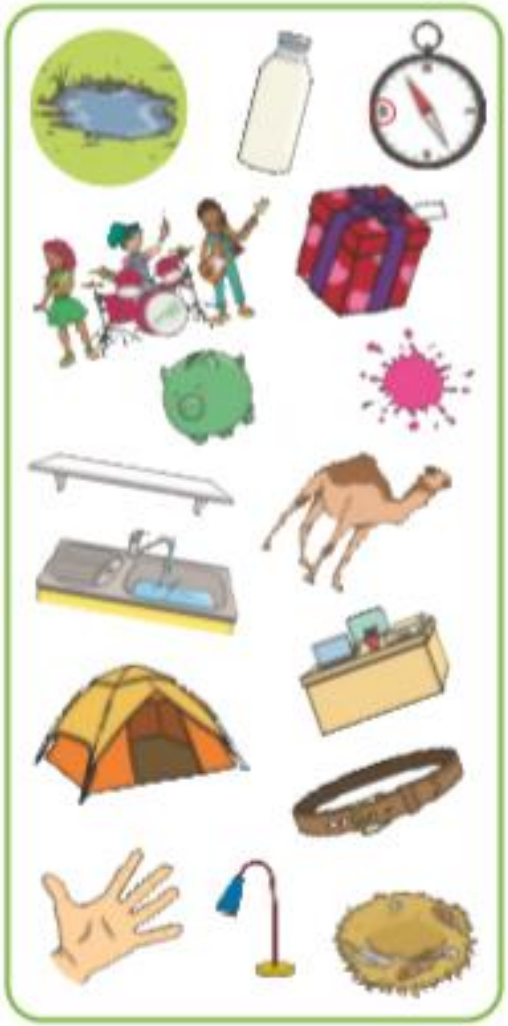

hand

milk

belt

sink

frog

spot

flag

twin

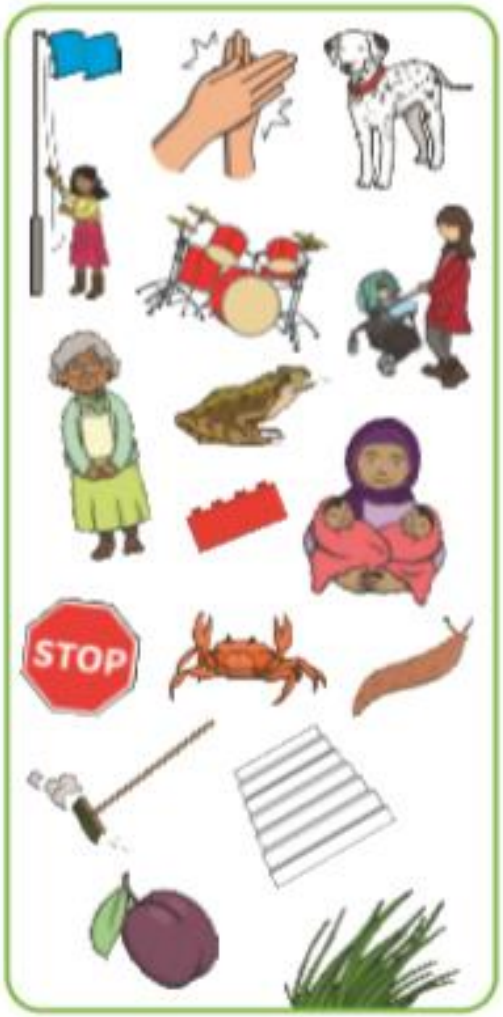

brush

clap

gran

plum

Phonics - Tuesday

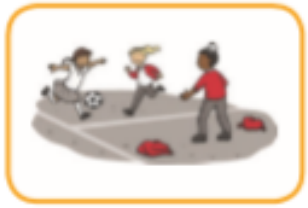

acorn

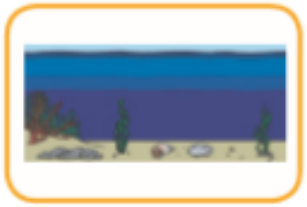

donkey

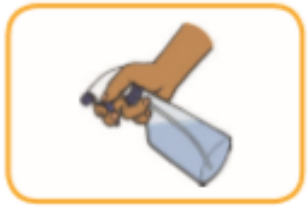

eight

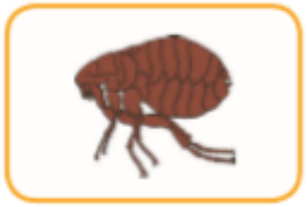

sea

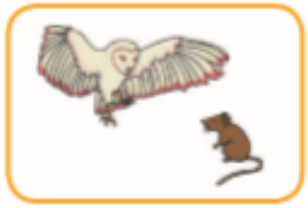

spray

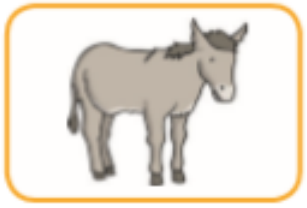

happy

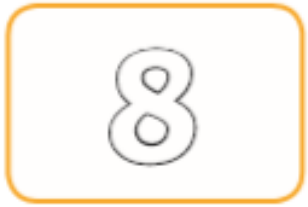

prey

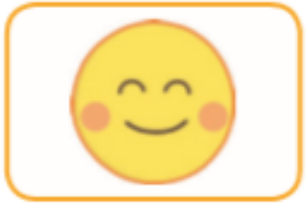

monkey

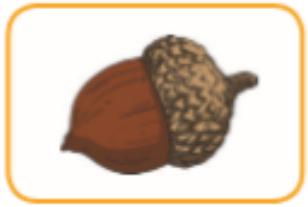

play

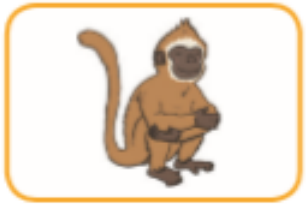

flea

Phonics - Wednesday

Read these words to a friend.

hoff 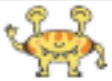

chin

plig 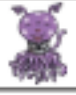

sheep

frung 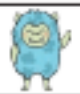

leap

phote 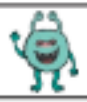

spray

landpot 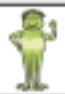

chatter

Can you create a list of alien words and read them?

Phase 5 Pictures and Captions Matching

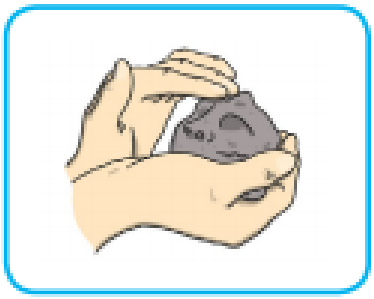

An elephant stomped on Philip's toes.

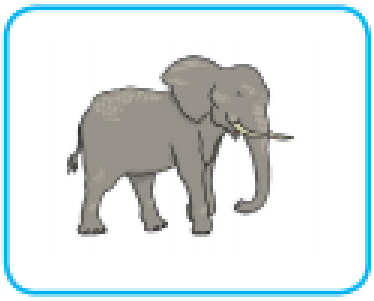

The crayons looked very new.

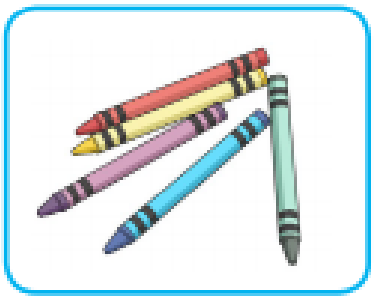

I'm going to make something out of clay today.

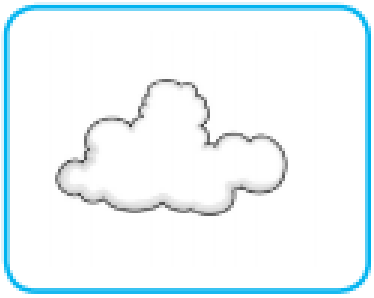

Oh, don't these clouds seem like puffs of smoke!

Phonics – Thursday

Blank

GPS - Monday

Sentence Substitution – Swap the underlined word with one in the box at the bottom of the page to change the sentence. Write the word chosen in the box to the right.

The knight climbed the mountain.	
There's an elephant on the lawn.	
I have thirteen crayons.	
Whisper to the whale.	
Drop the chief at the station.	

chef skirts school bird soil

GPS – Wednesday1

Grammar and Punctuation

Challenge Cards

Grammar and Punctuation

1.

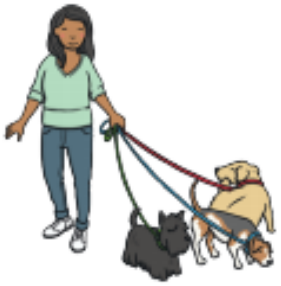

Which word completes the sentence?

He took his dog to the park.

She took her three _____ to the park.

- doges
- dogs
- dog

Grammar and Punctuation

2.

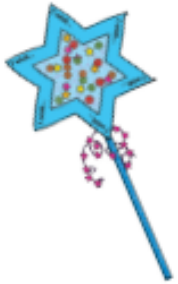

Which sentence is correct?

- I made ten wishes.
- I made ten wish.
- I made ten wishs.

Grammar and Punctuation

3.

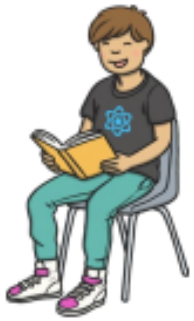

Which suffix completes the sentence?
I like read___ to my teacher.

- -er
- -ing
- -ed

GPS – Wednesday2

Grammar and Punctuation

Challenge Cards

Grammar and Punctuation

4.

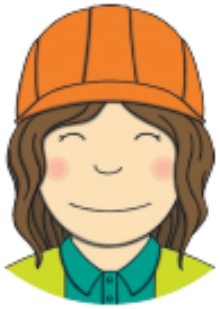

Which sentence is correct?

- My mum is a build**ing**.
- My mum is a build**ed**.
- My mum is a build**er**.

Grammar and Punctuation

5.

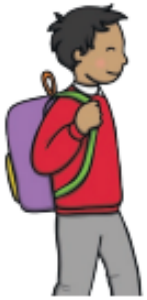

Write the word that completes the sentence.

Today, I will walk to school.

Last week, I _____ to school.

Grammar and Punctuation

6.

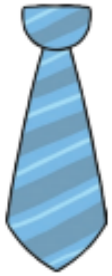

Can you write the opposite of these words by adding the prefix **un-**?

- kind
- happy
- tie

Year 2 Common Exception Words

door	should	old	father
floor	would	cold	class
poor	who	gold	grass
because	whole	hold	pass
find	any	told	plant
kind	many	every	path
mind	clothes	great	bath
behind	busy	break	hour
child	people	steak	move
children	water	pretty	prove
wild	again	beautiful	improve
climb	half	after	sure
most	even	fast	sugar
only	money	last	eye
Mrs	Christmas	even	everybody
both	Mr	past	could
parents			

GPS – Thursday

Word Search

How many of your words can you find in this word search? There are 14 altogether!

c	o	u	l	d	a	u	r	a	g	u	s
h	q	p	y	e	l	p	o	e	p	d	s
i	j	d	n	i	k	u	b	g	w	l	m
l	g	p	v	y	p	r	e	t	t	y	p
d	d	r	c	p	y	t	a	l	h	m	h
r	d	o	o	s	h	o	u	l	d	e	p
e	x	v	x	e	w	a	t	e	r	e	a
n	q	e	h	c	j	q	i	k	r	v	r
i	z	r	a	o	f	k	f	w	b	l	e
f	o	z	b	e	c	a	u	s	e	t	n
z	l	i	a	w	h	o	l	e	n	h	t
r	d	s	s	z	t	n	n	e	i	b	s

GPS – Thursday 2

GPS – Friday1

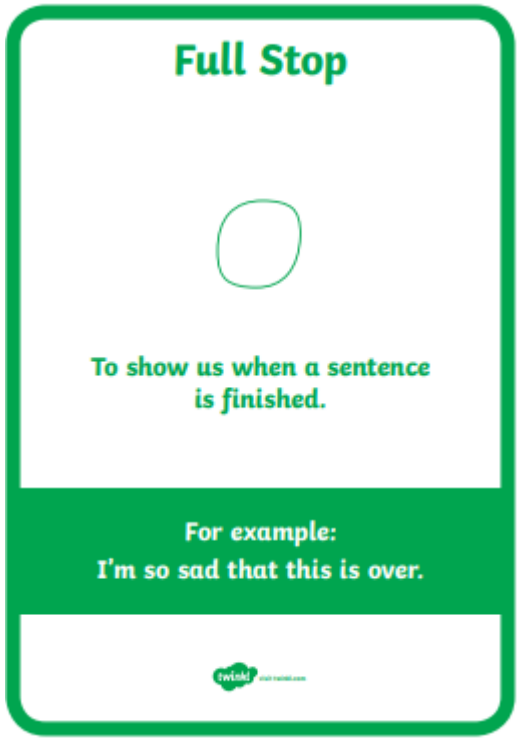

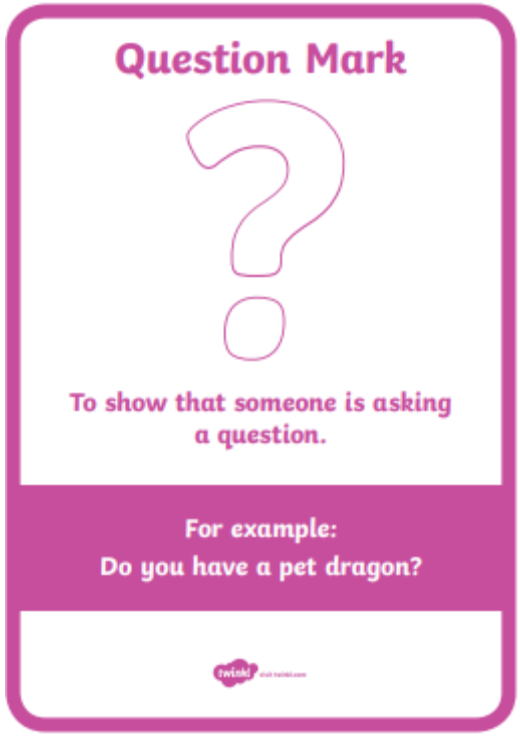

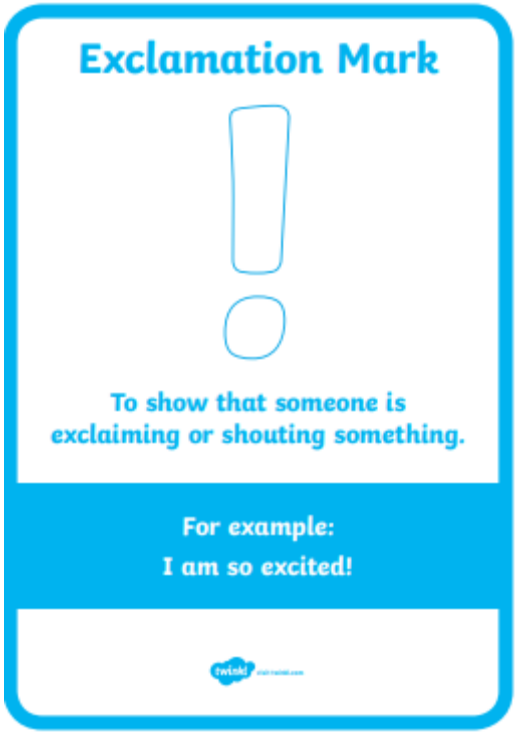

Discuss the use of the full stop, question mark and exclamation mark.

GPS – Friday2

Question Mark, Exclamation Mark or Full Stop?

Add a question mark, exclamation mark or full stop in the box to finish off the sentence correctly.

a)

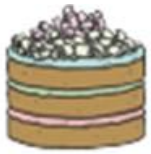

Do you like cake ☐

b)

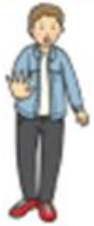

Look out ☐

c)

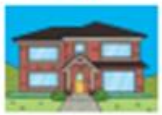

Dad is mowing the lawn ☐

d)

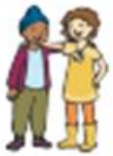

Would you like to play with me ☐

e)

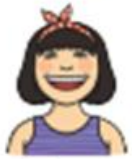

Well done Riley ☐

f)

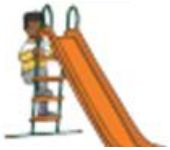

Sam went down the slide ☐

a)

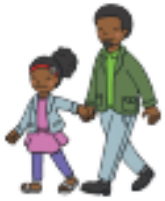

Would you like to go for a walk ☐

b)

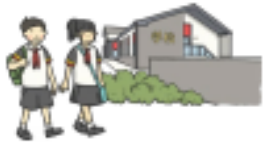

Sarah went to school ☐

c)

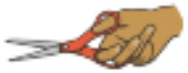

Be careful ☐

d)

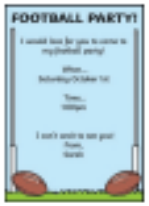

What time does the party start ☐

e)

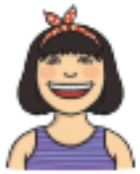

I'm so excited ☐

f)

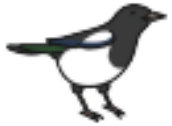

The bird was singing in the tree ☐

Blank

English – Monday1

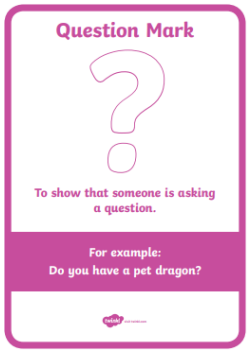

How will you find out information about farming? You could read books, look online with an adult and/ or watch video clips. What do you already know about farming? Discuss this. What would you like to find out about faming?

Write at least three questions with space for the answers underneath.

Question 1

Answer

English – Monday2

Question 2

Answer

English – Monday3

Question 3

Answer

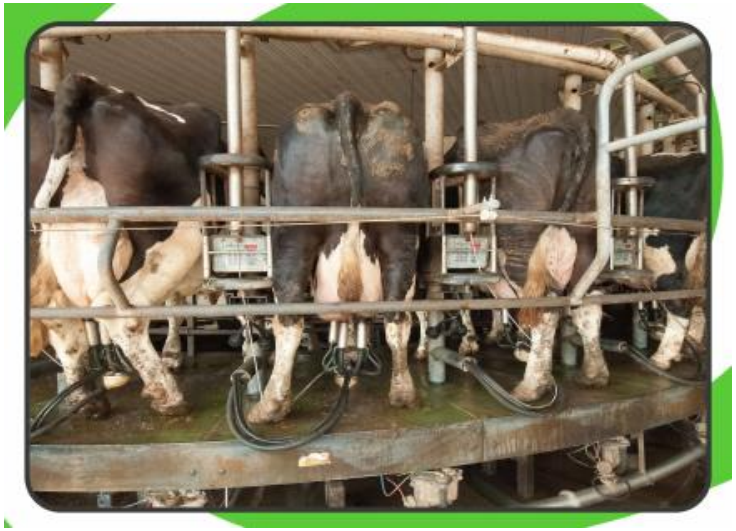

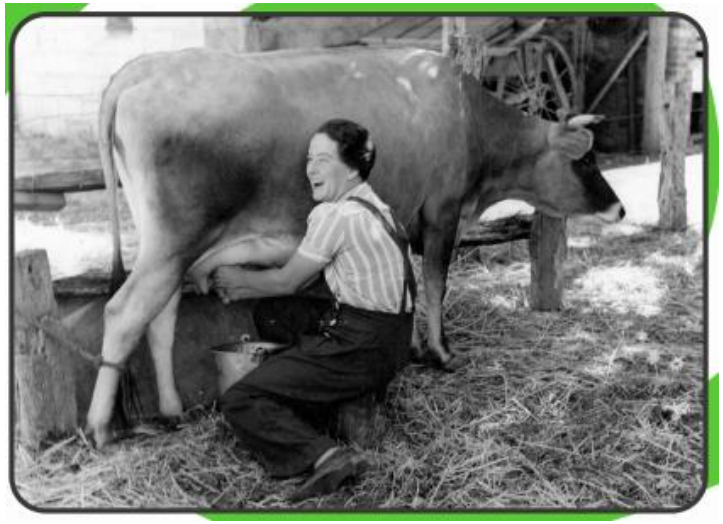

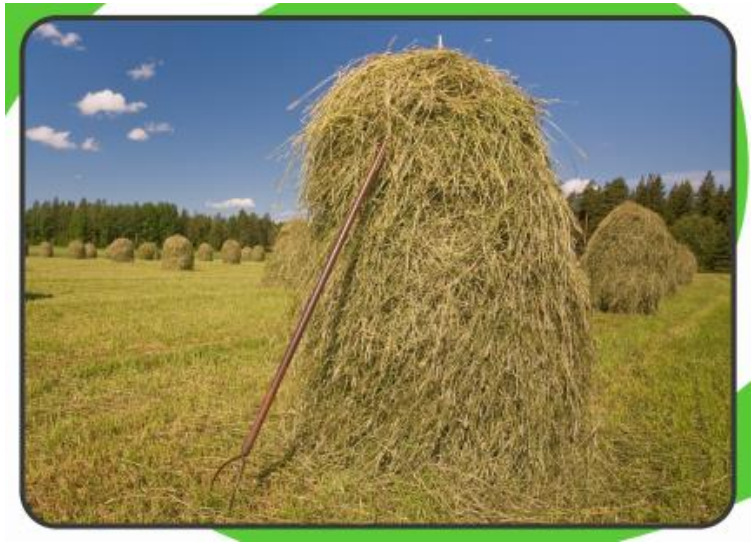

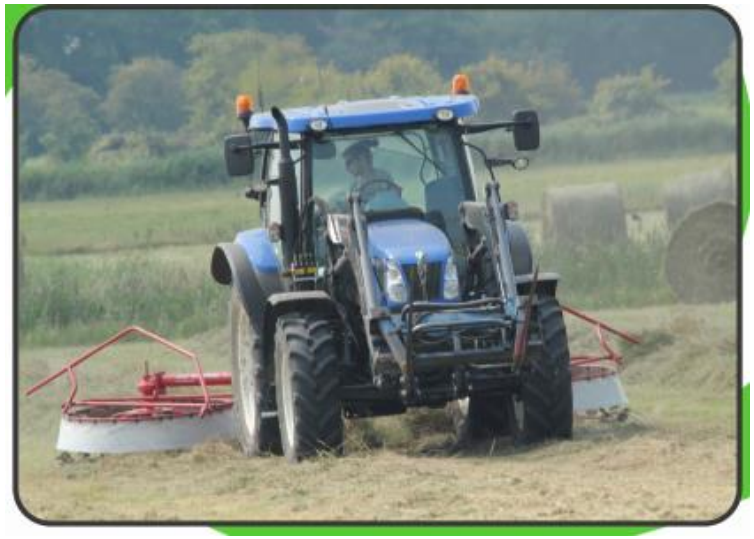

English – Tuesday1

What do you notice? Circle the pictures of farming in the past.

English – Tuesday2

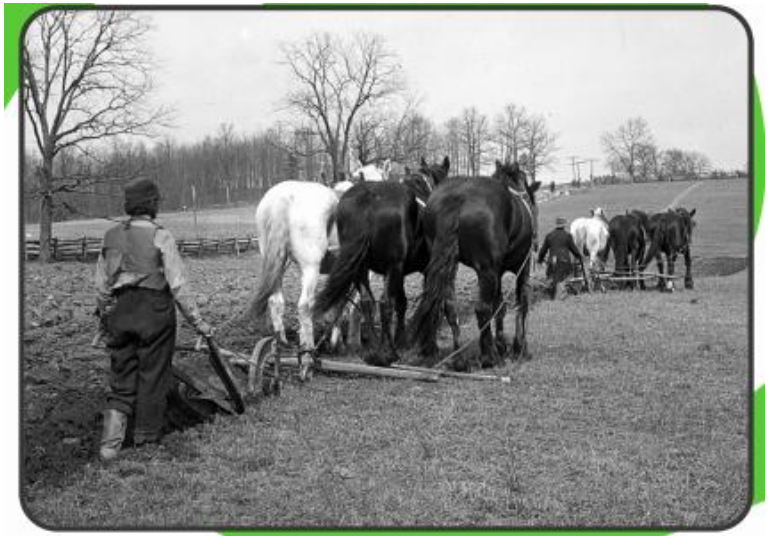

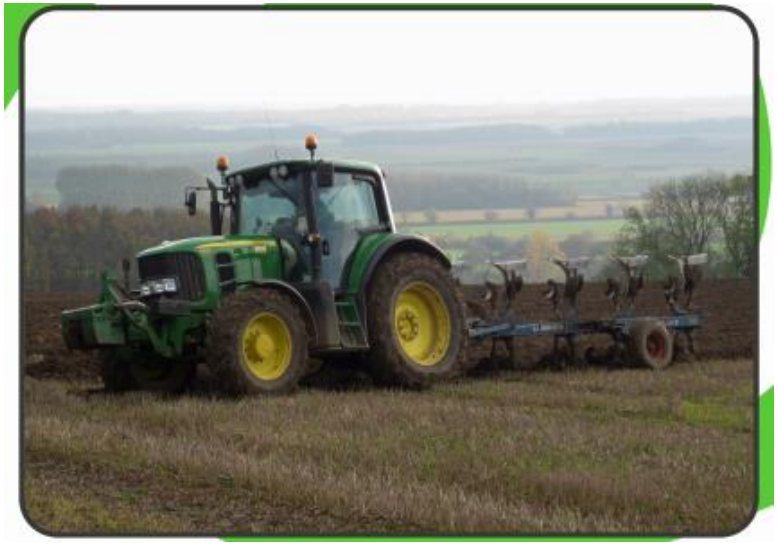

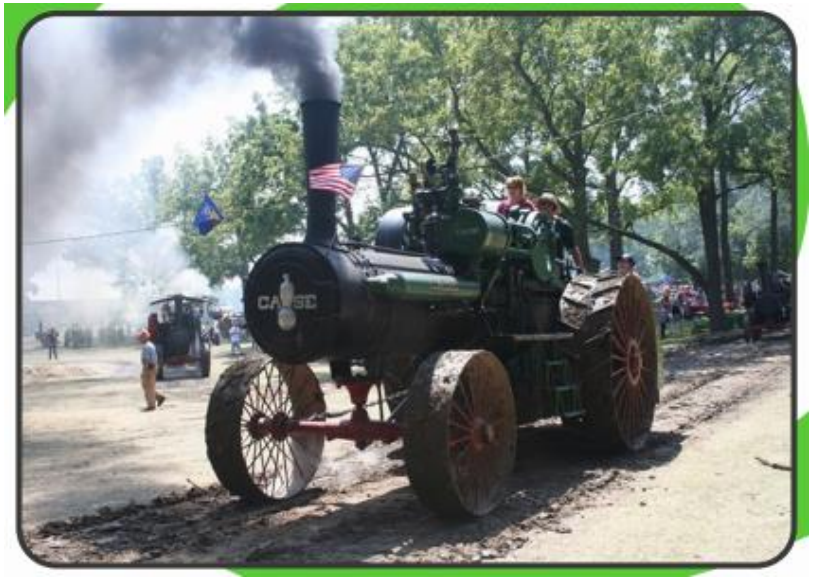

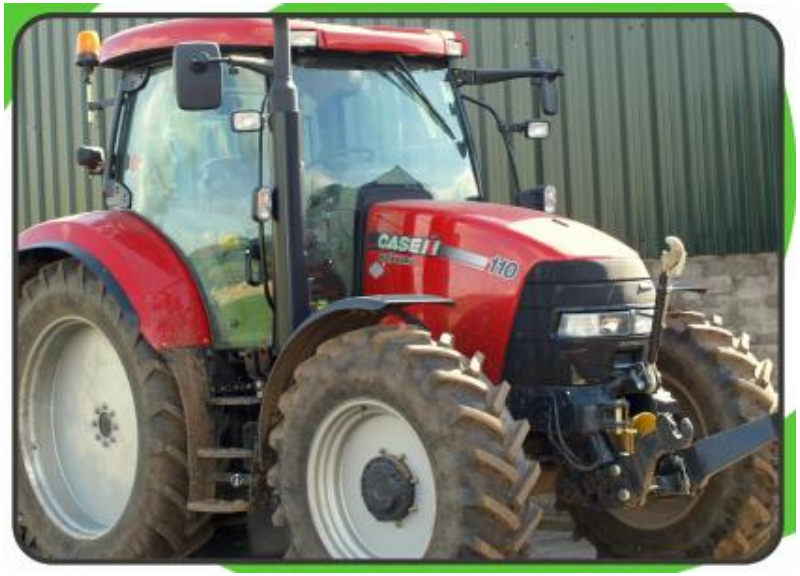

English – Tuesday 3

Write down some of the facts you have learnt from your research.

English – Wednesday

Draw and colour your favourite meal. Label each item of food. Discuss where the food comes from.

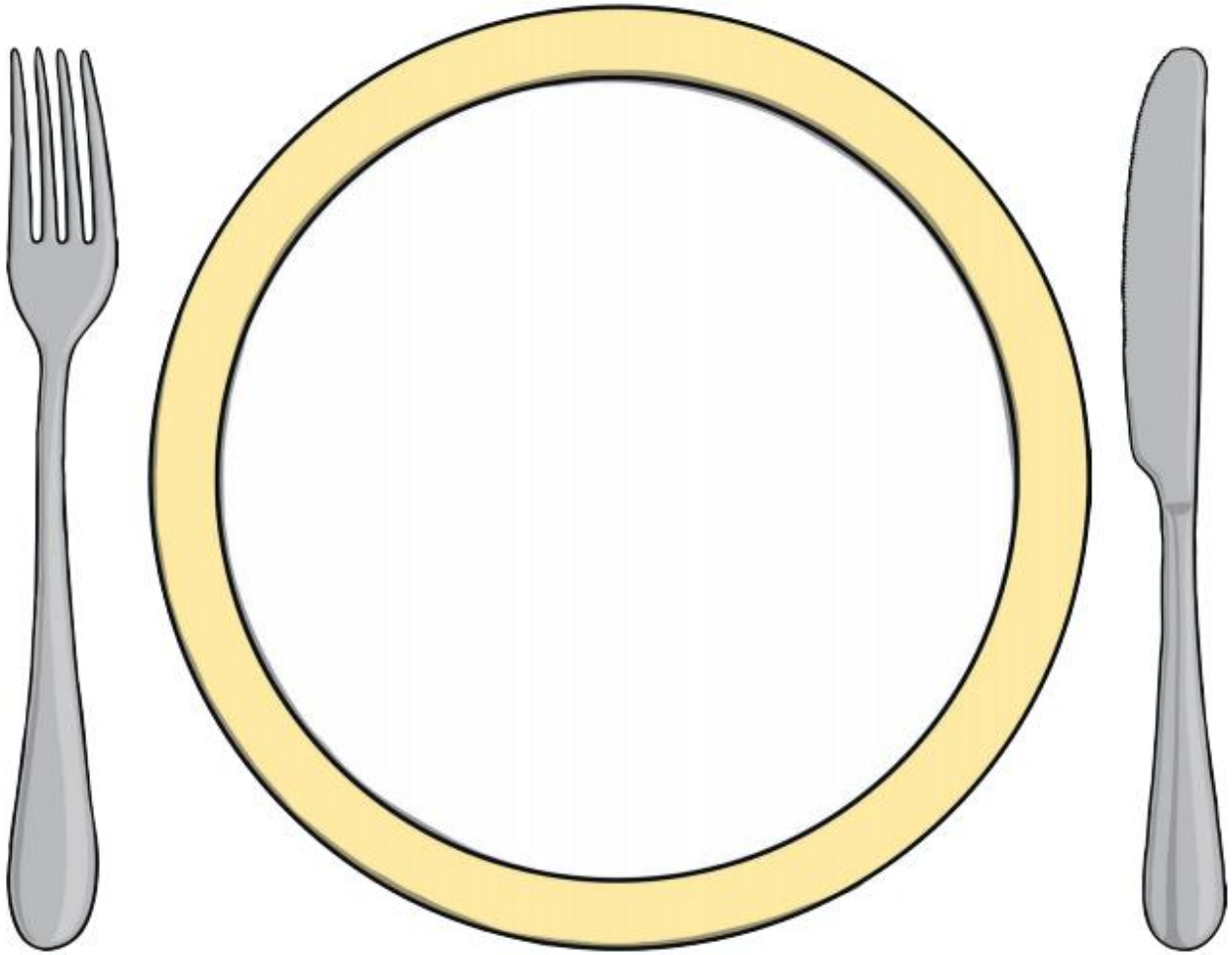

English – Thursday1

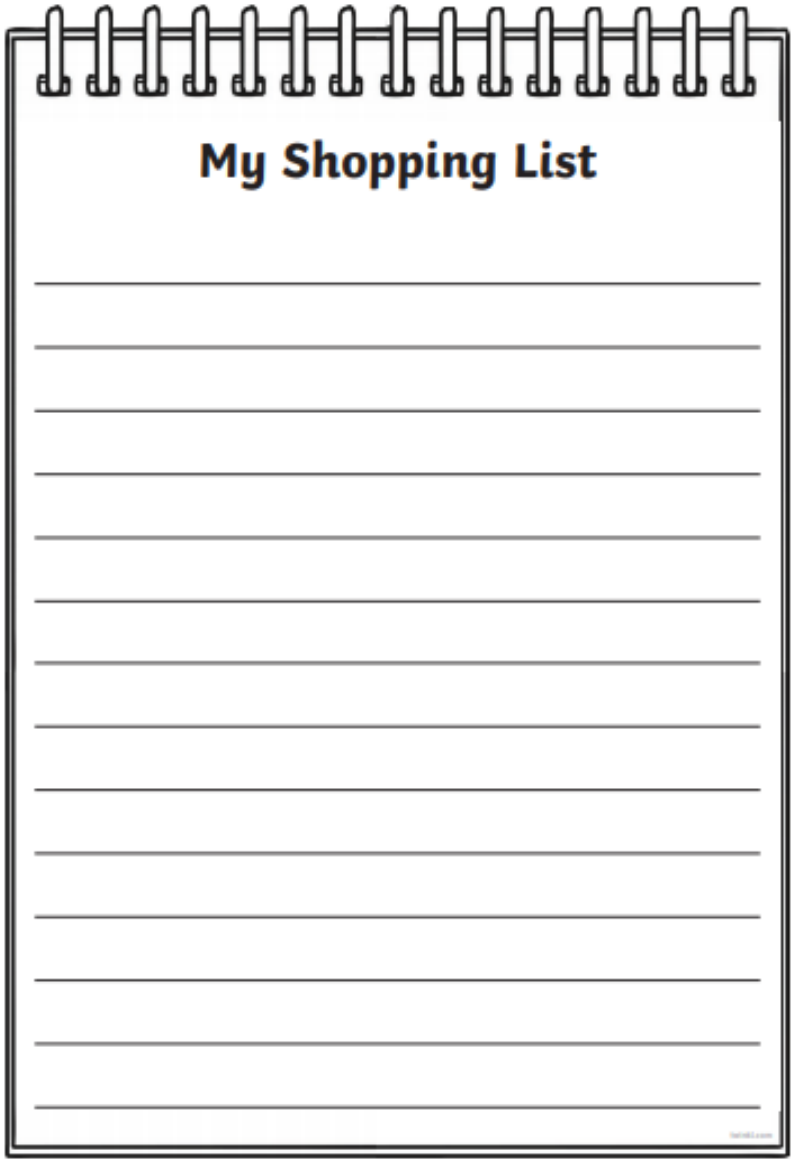

English – Thursday2

From a Plant or an Animal?

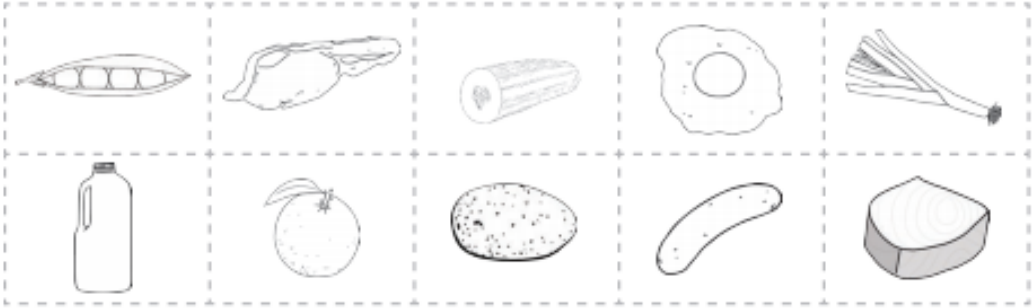

Cut and stick the pictures into the correct circle.

Plant

Animal

visit twinkl.com

Blank for cutting activity

English – Friday1

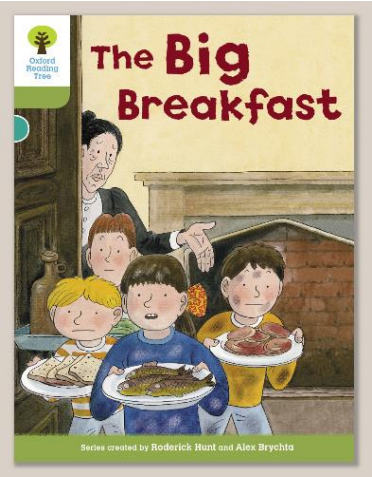

Re-read page 28. Why would Lord Plum want his newspaper ironed?

What would you like and dislike about being a servant?

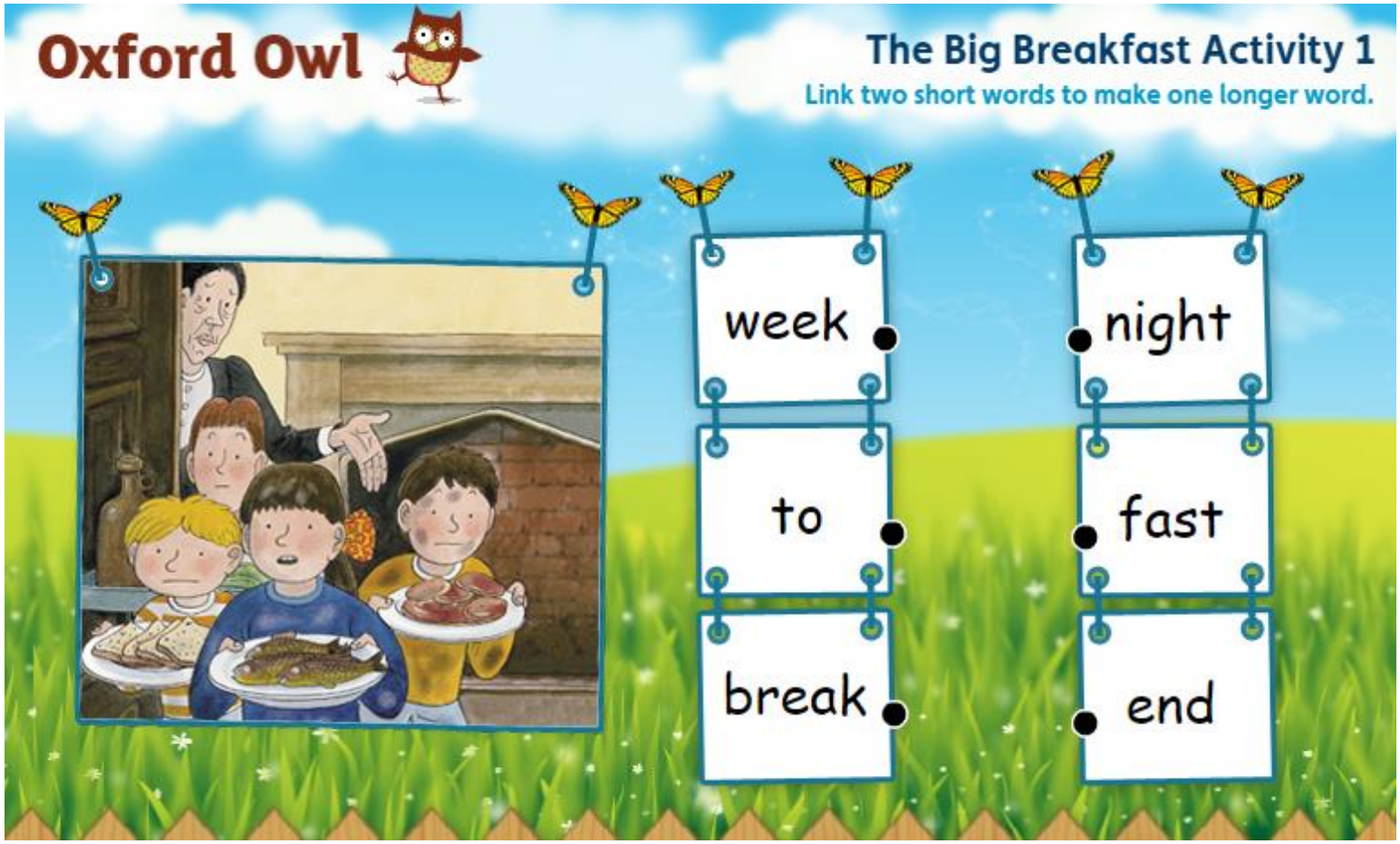

English – Friday2

On page 7 point to the word blueberry. Blueberry is made up of two words. Can you and an adult at home find other words that are made up of two different words in the book?

Maths – Monday1

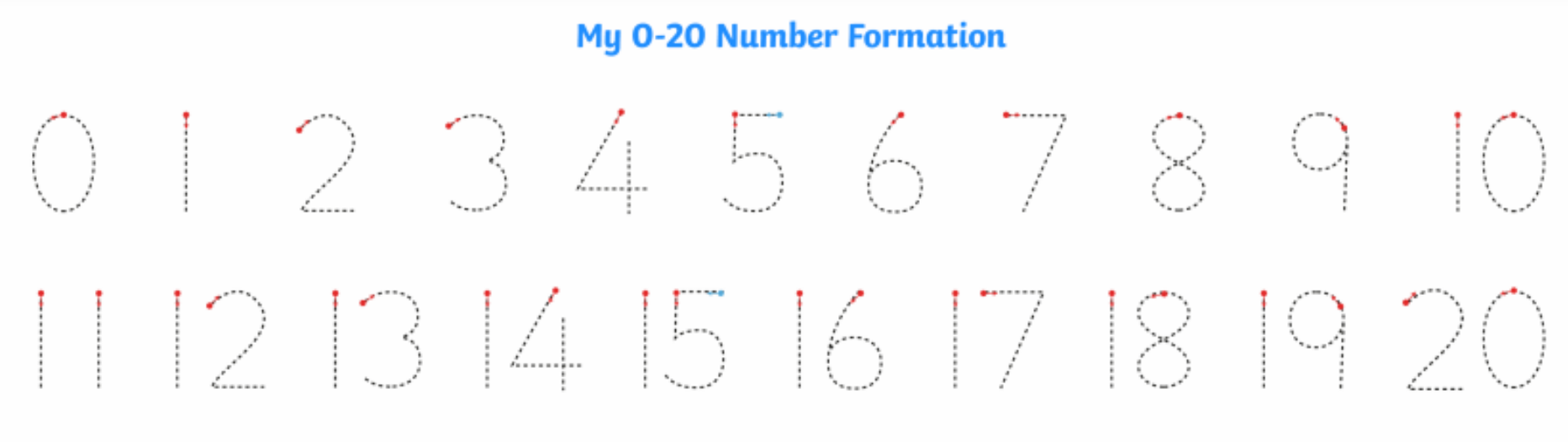

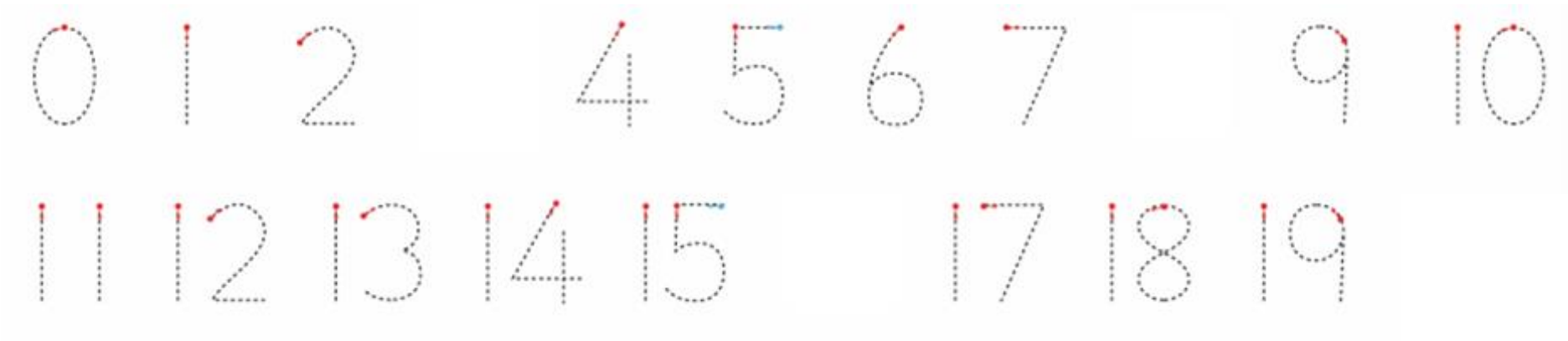

Can you form the numbers correctly? Can you form the missing numbers correctly?

Maths – Monday2

Fill in the missing numbers.

1	2	3	4	5		7	8		10
11	12		14	15	16	17		19	20
	22	23	24	25		27	28	29	30
31		33	34	35	36	37	38	39	
41	42	43				47	48	49	50

Maths – Tuesday & Wednesday

1	2	3	4	5	6	7	8	9	10
11	12	13	14	15	16	17	18	19	20
21	22	23	24	25	26	27	28	29	30
31	32	33	34	35	36	37	38	39	40
41	42	43	44	45	46	47	48	49	50
51	52	53	54	55	56	57	58	59	60
61	62	63	64	65	66	67	68	69	70
71	72	73	74	75	76	77	78	79	80
81	82	83	84	85	86	87	88	89	90
91	92	93	94	95	96	97	98	99	100

How Many Tens and Ones?

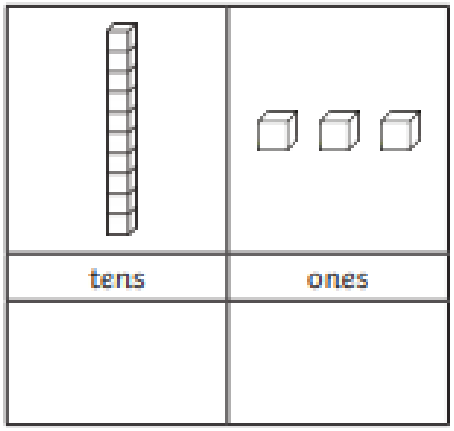

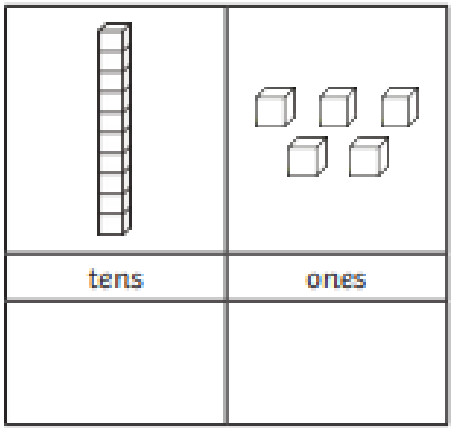

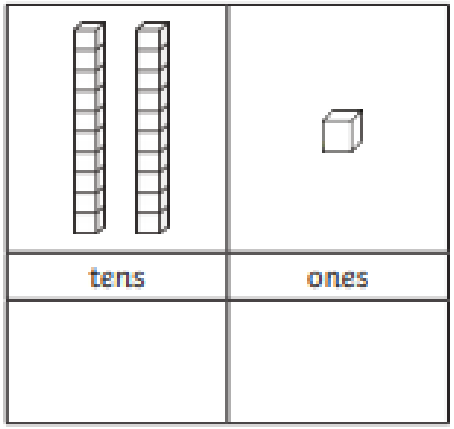

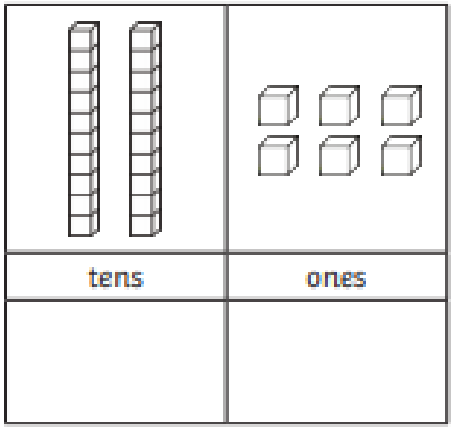

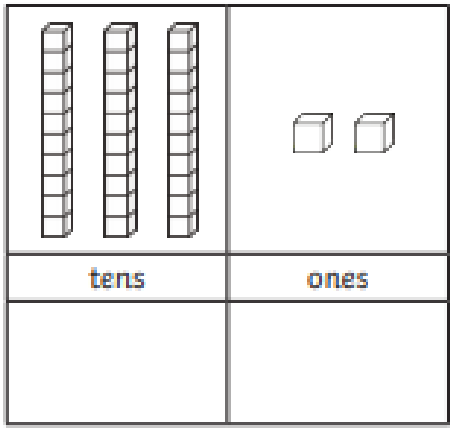

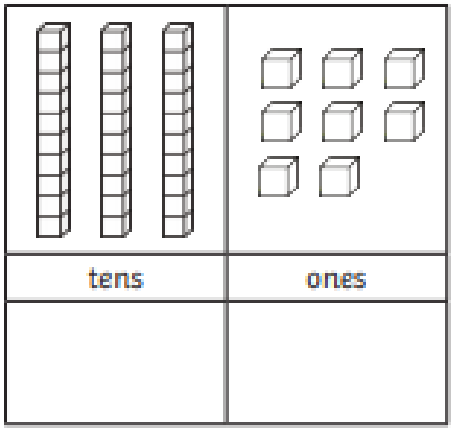

Maths – Thursday1

Maths – Thursday2

How Many Tens and Ones?

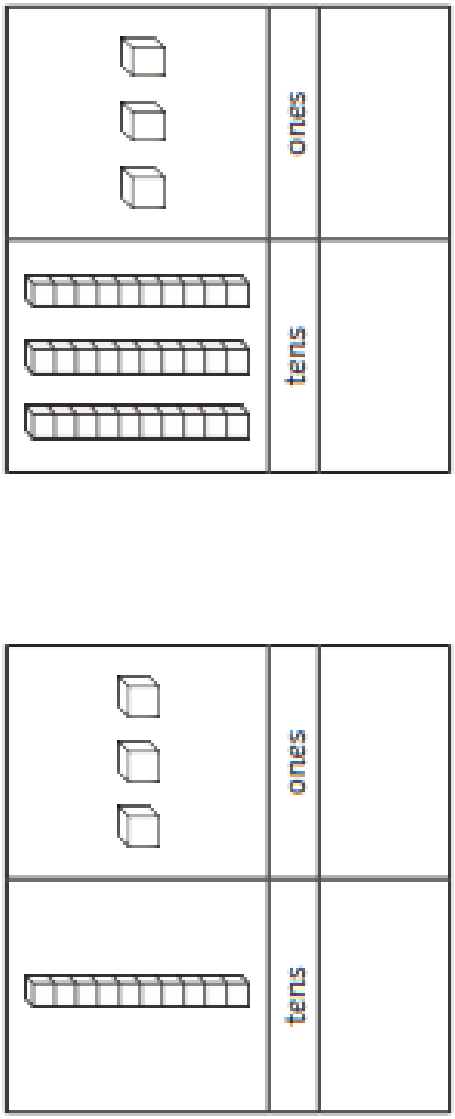

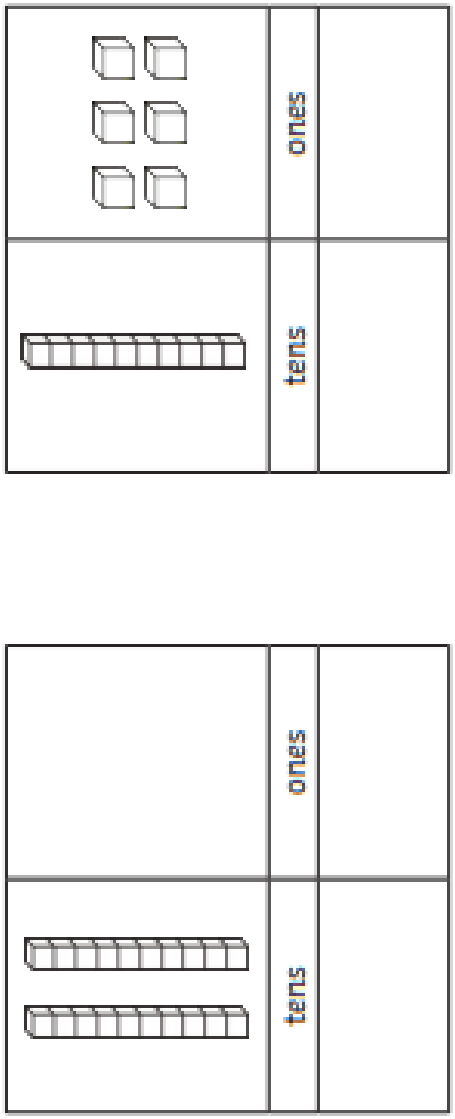

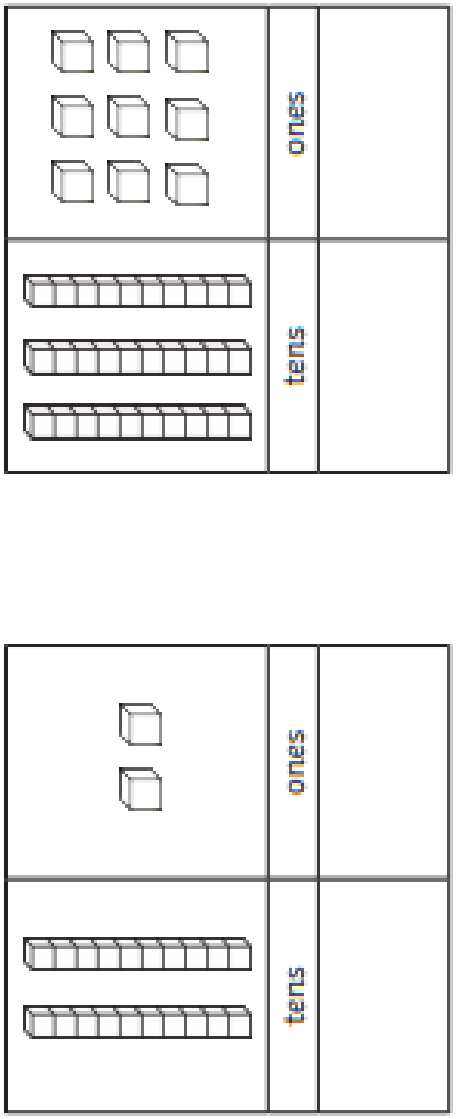

Maths – Friday1

100 15 0 83 2 22 10 9 55 14 45 60 51 97 36 70 96 68 88 9 25 28 89 12

Which place value chart represents 2 tens and 3 ones?

A.

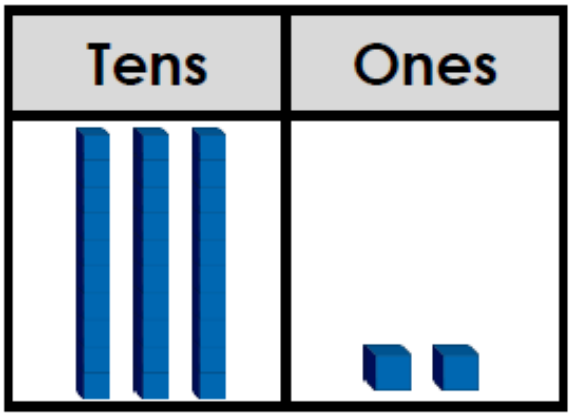

B.

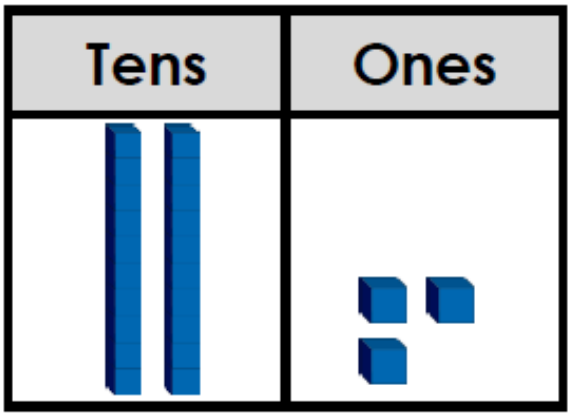

Match the numbers to the correct place value chart.

A.

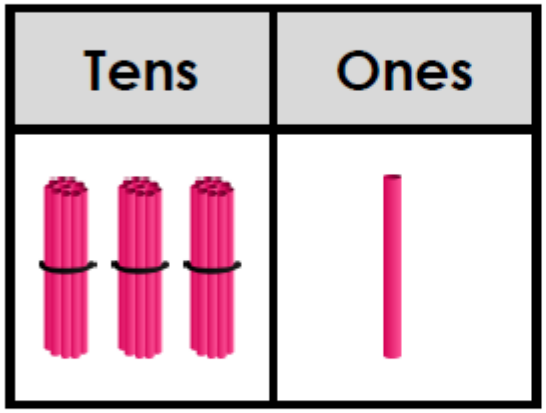

B.

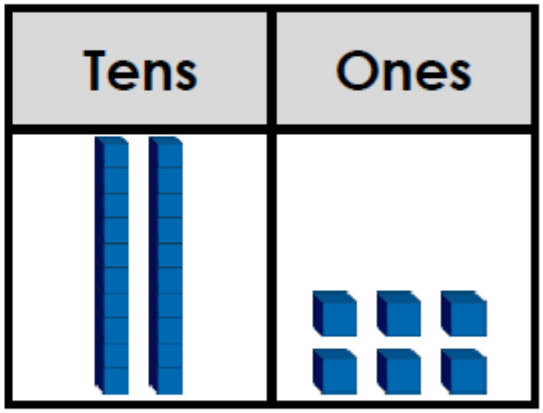

26 31 21

VF

Maths – Friday2

Maths – Friday3

I want to show 26. Draw the missing ones.

Tens	Ones
10 10	1 1

Grace is trying to make the number 39.
Is she right? Can you explain your answer?

Tens	Ones
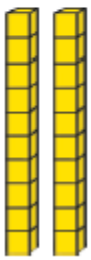	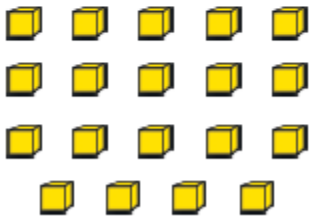

Does her work show 39?